Name : _____ Class : _____

Fractions

1.

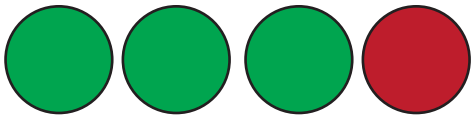

What fraction does 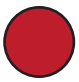 represent ?

___ ___ ___ ___ ___ ___

2 .

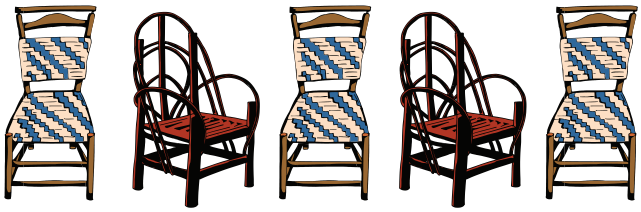

What fraction do 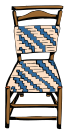 represent ?

___ ___ ___ ___ ___ ___

3 .

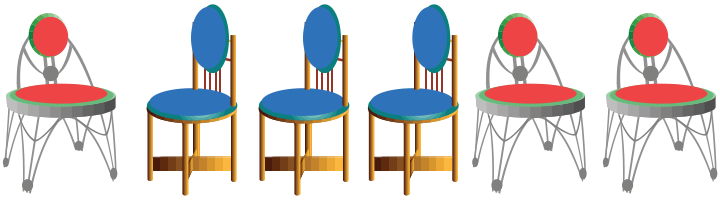

What fraction do 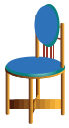 represent ?

___ ___ ___ ___ ___ ___

4 .

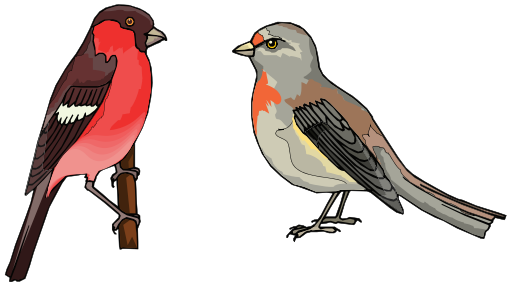

What fraction does 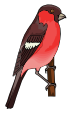 represent ?

___ ___ ___ ___ ___ ___

5 .

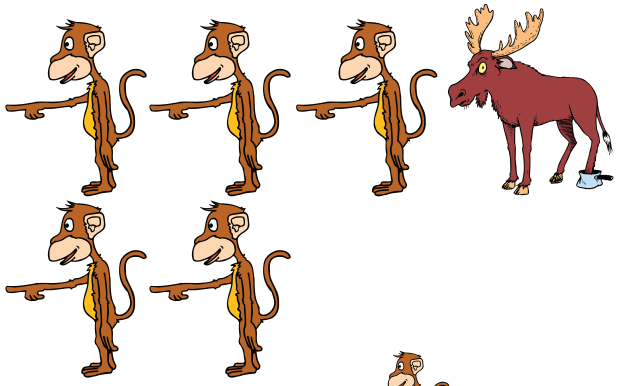

What fraction do 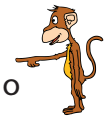 represent ?

___ ___ ___ ___ ___ ___

6 .

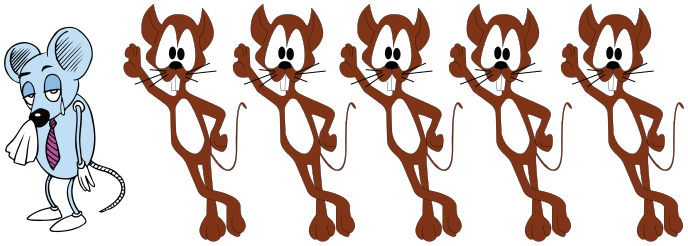

What fraction does 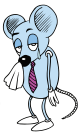 represent ?

___ ___ ___ ___ ___ ___